Data Handling SATS style questions

14

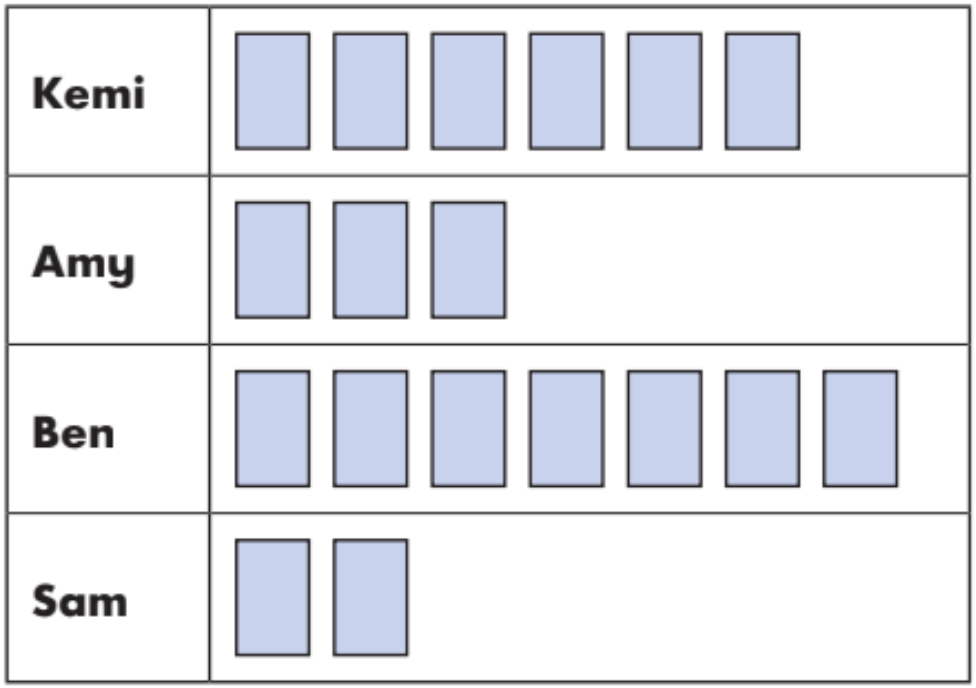

The chart shows the number of stickers four children have.

Kemi has more stickers than Sam.

How many **more**?

10 Ben makes a tally chart of his toys.

Toys in my box	Tally
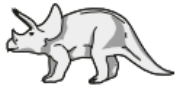	III
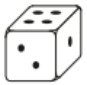	II
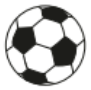	~~IIII~~ I
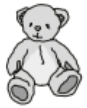	I

Tick **one** box below that shows all of Ben's toys.

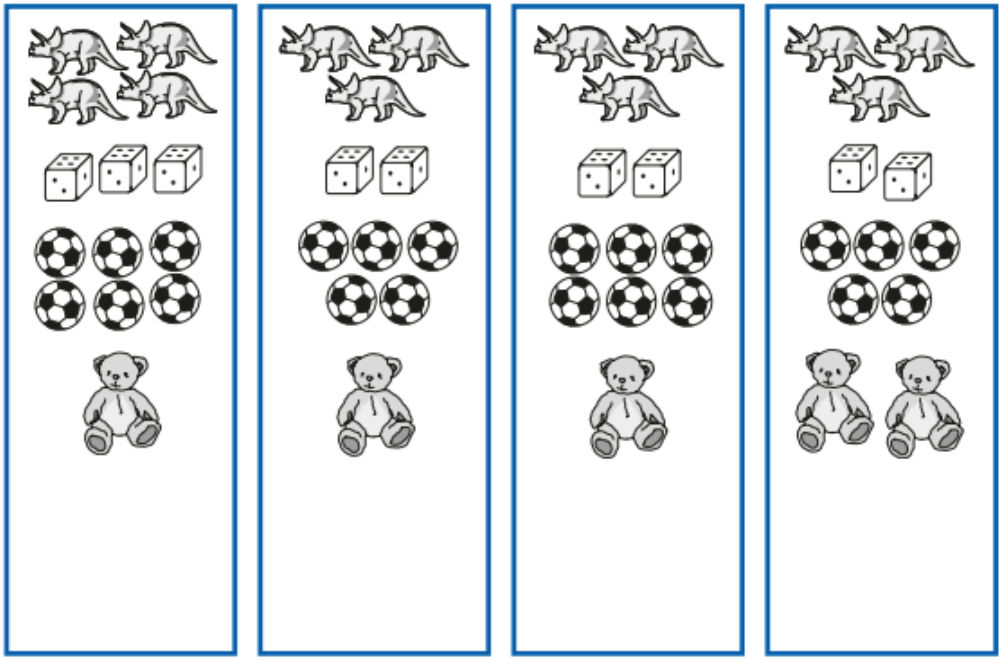

10

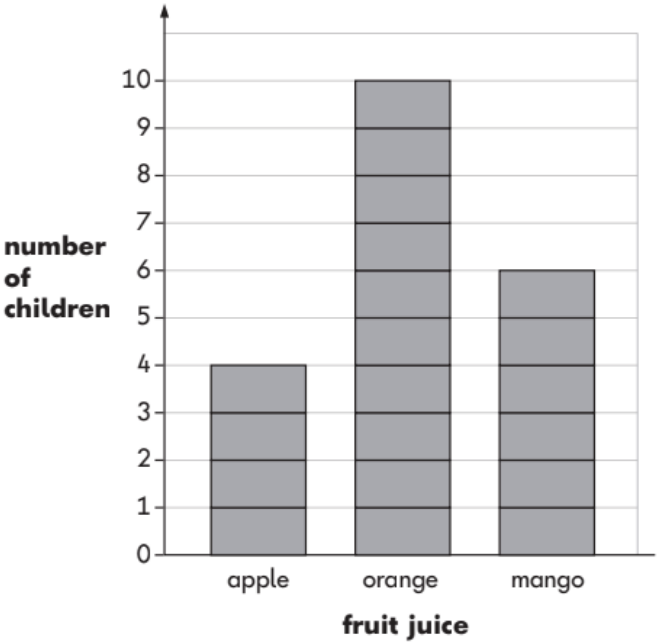

20 children choose their favourite fruit juice.

The chart shows the results.

(a) How many **more** children choose orange than apple?

children

(b) Another boy joins the group.

He chooses **mango** juice.

Add this information to the chart.

27

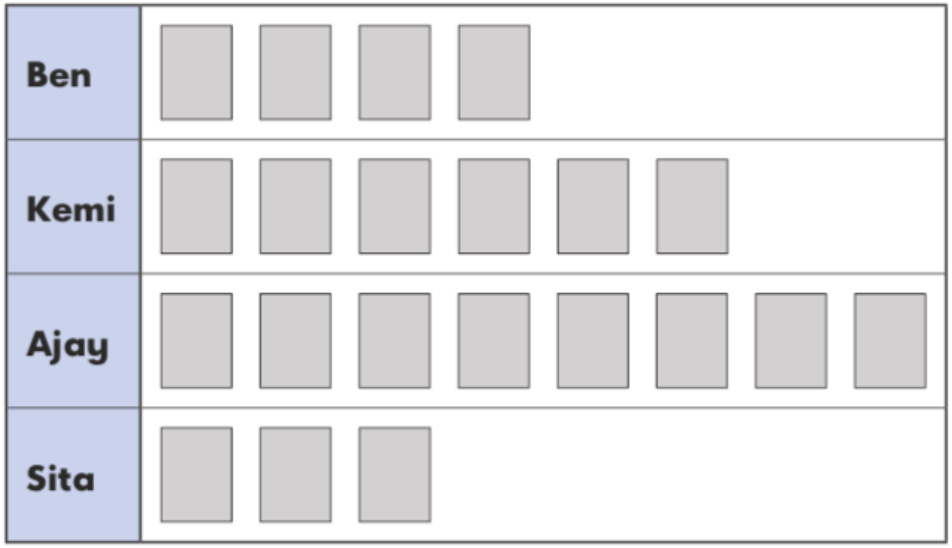

Some children make a chart of how many books they read in a week.

Key: ▢ stands for **1** book

Which children read **fewer than 5** books?

Circle them.

Ben **Kemi**

Ajay **Sita**

22

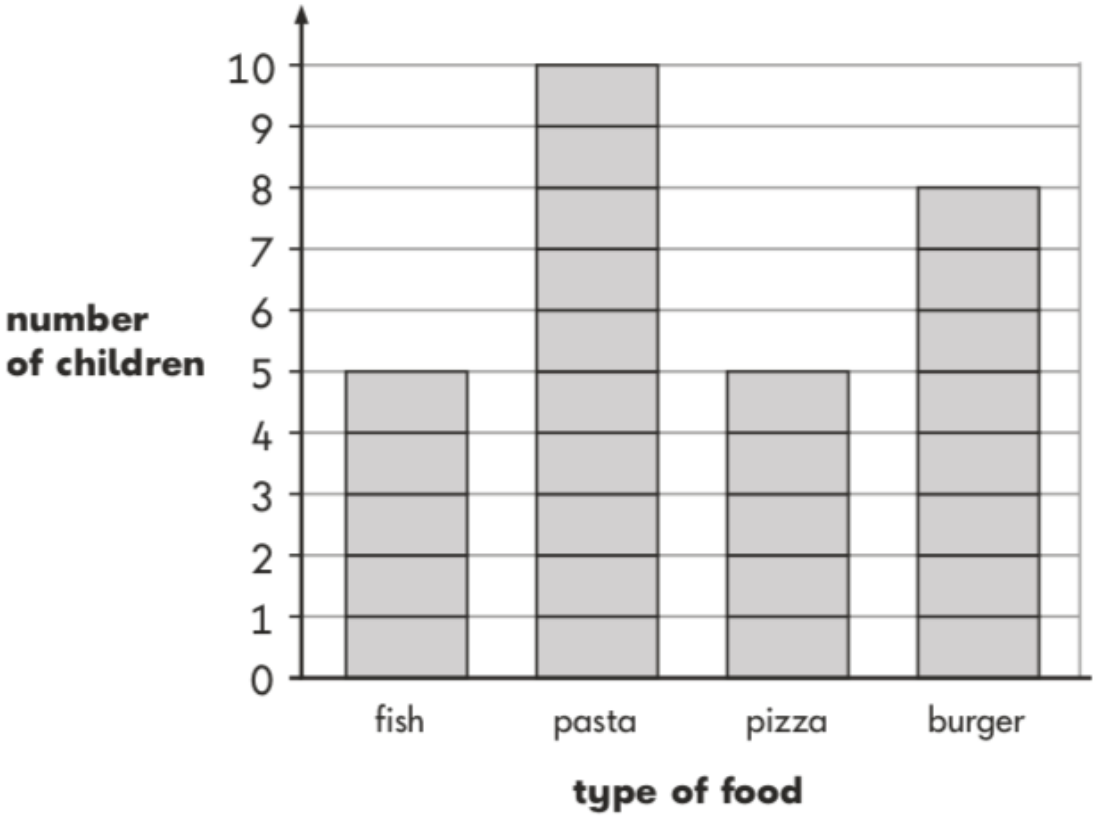

This chart shows what class 2 ate for lunch today.

Fewer children ate pizza than burger.

How many fewer?

children